Under the Sea

Brain Teaser

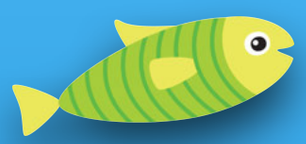

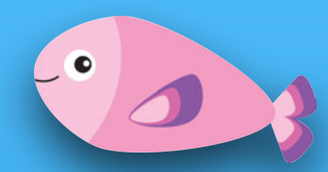

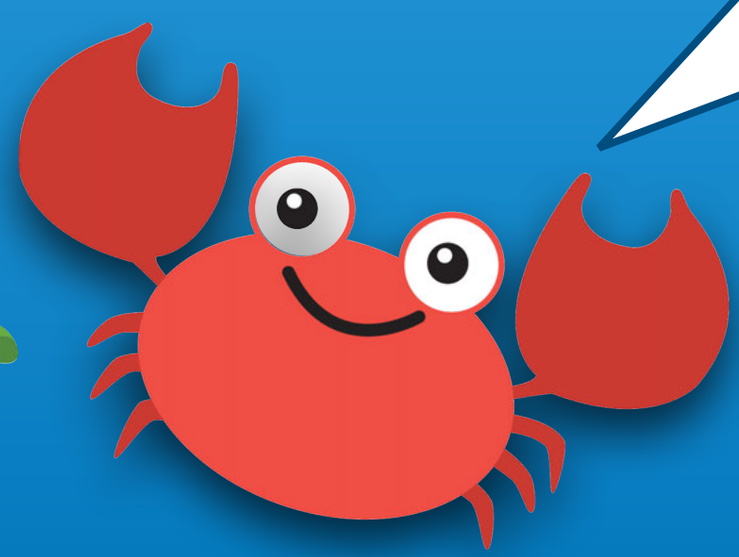

Are you ready to tease your brain?!

Next

Can you work out what number each sea creature in these addition grids represents?

7	+	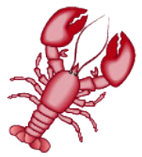	=	20
+		+		
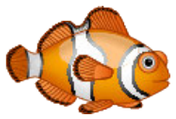	+	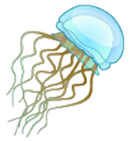	=	18
=		=		
13		25		

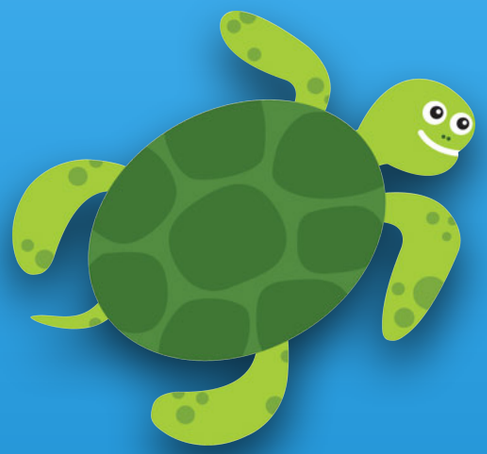

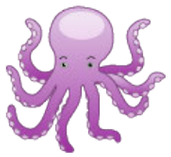	+	11	=	28
+		+		
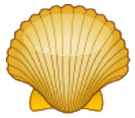	+	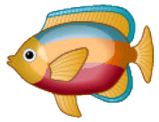	=	23
=		=		
21		30		

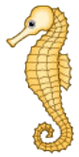	+	9	+	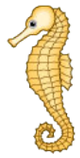	=	33
+		+		+		
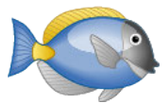	+	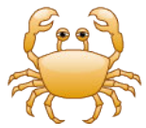	+	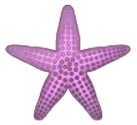	=	38
=		=		=		
27		26		18		

Back

Next

How many did you get right?!

7	+		=	20
+		+		
	+		=	18
=		=		
13		25		

= 13

= 12

= 6

	+	11	=	28
+		+		
	+		=	23
=		=		
21		30		

= 17

= 4

= 19

	+	9	+		=	33
+		+		+		
	+		+		=	38
=		=		=		
27		26		18		

= 12

= 15

= 17

= 6

Back

Next

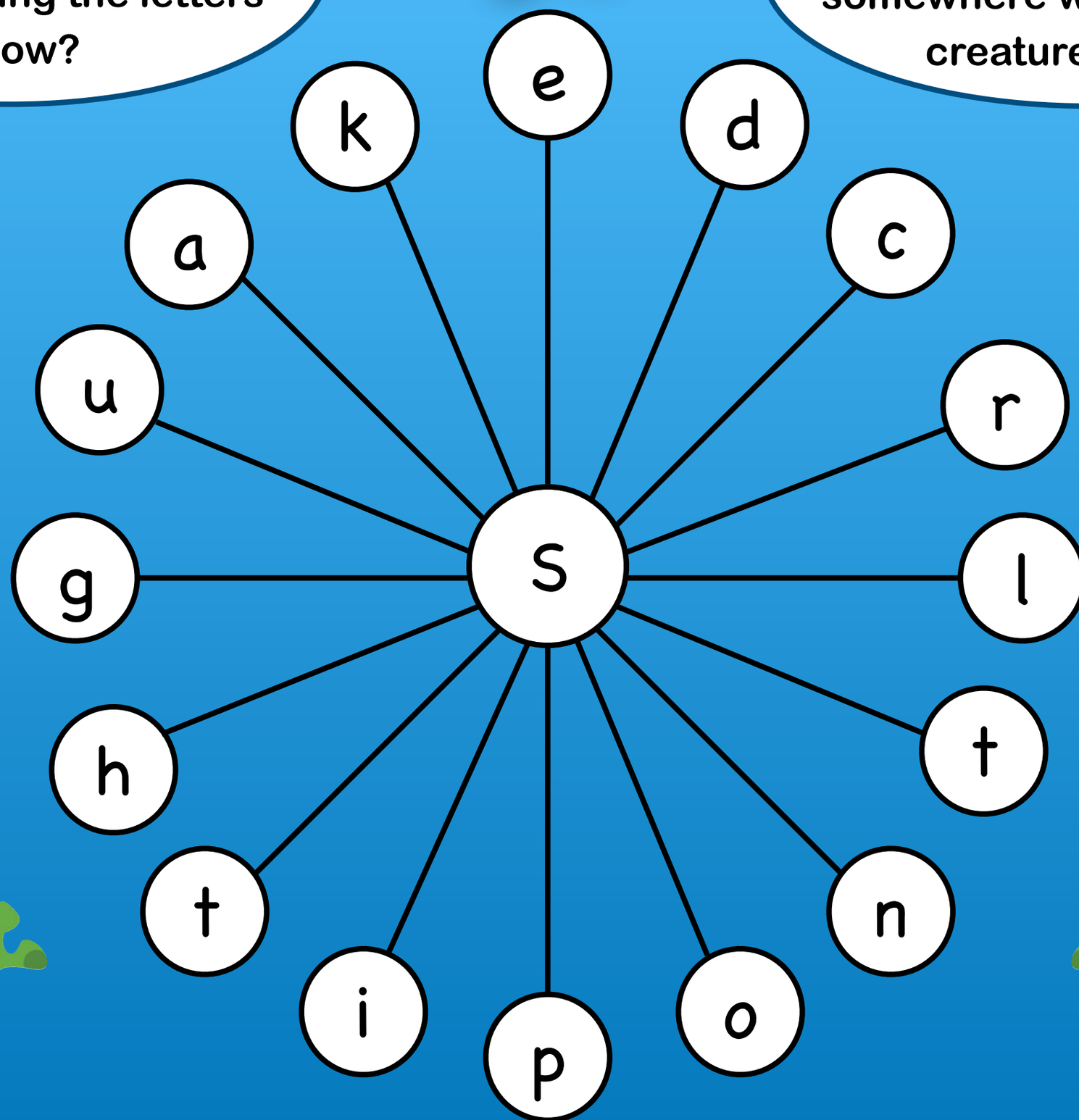

How many sea creature's names can you make using the letters below?

The central letter 'S' MUST be used somewhere within each sea creature's name!

You can use each letter more than once in a name!

Back

Next

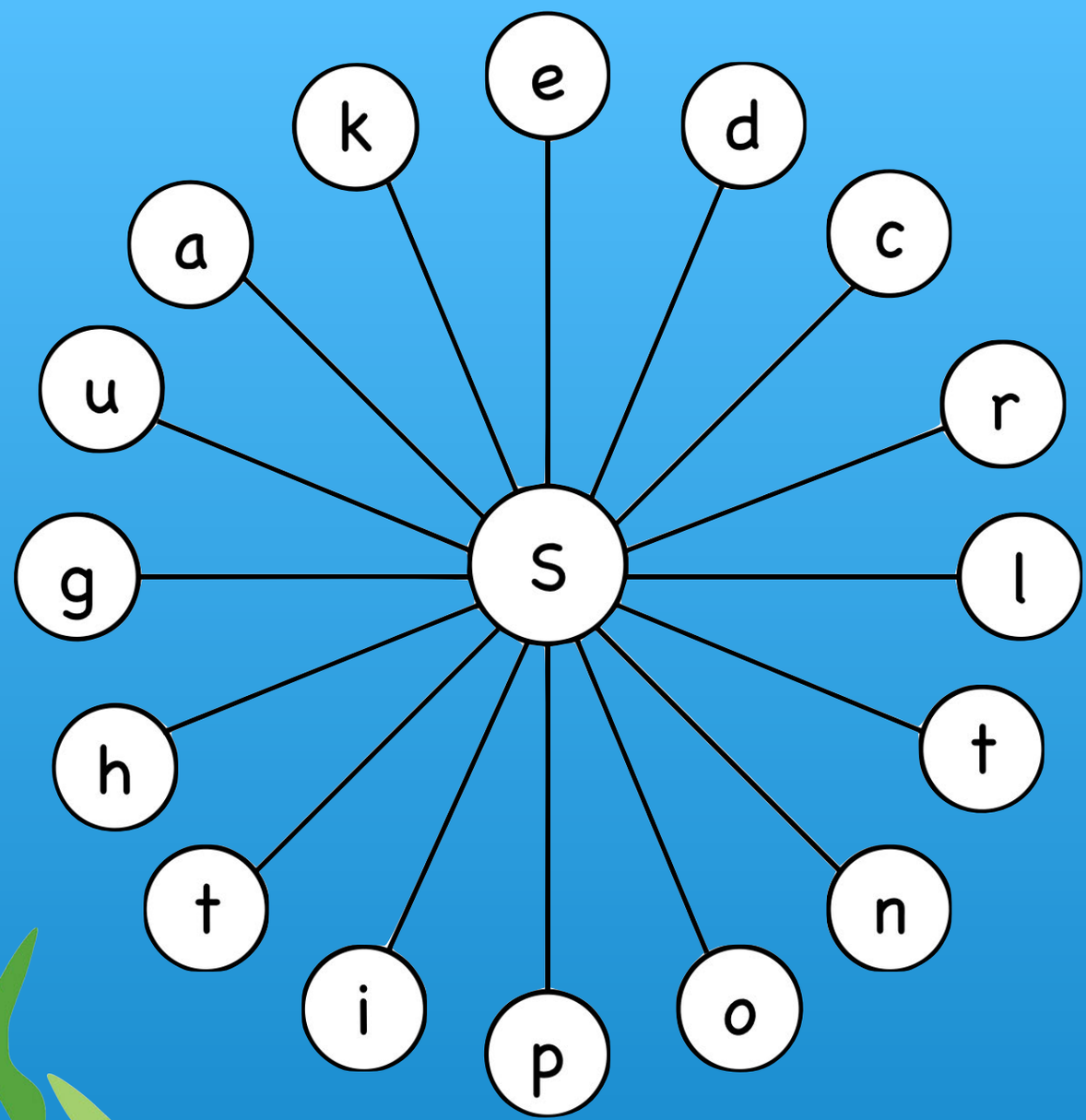

Here are some possible answers:

shark

octopus

seahorse

sea urchin

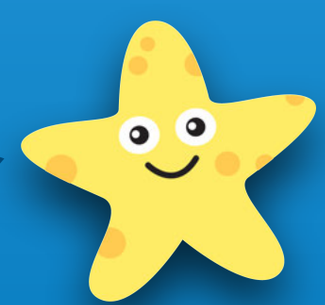

Did you get any of these names?

Did you find any that aren't on this list?

Back

Next

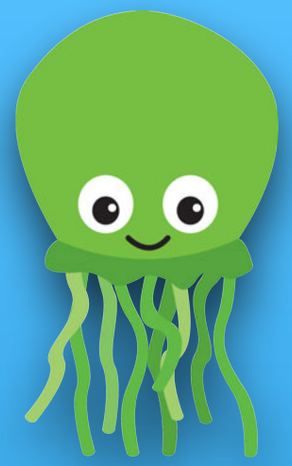

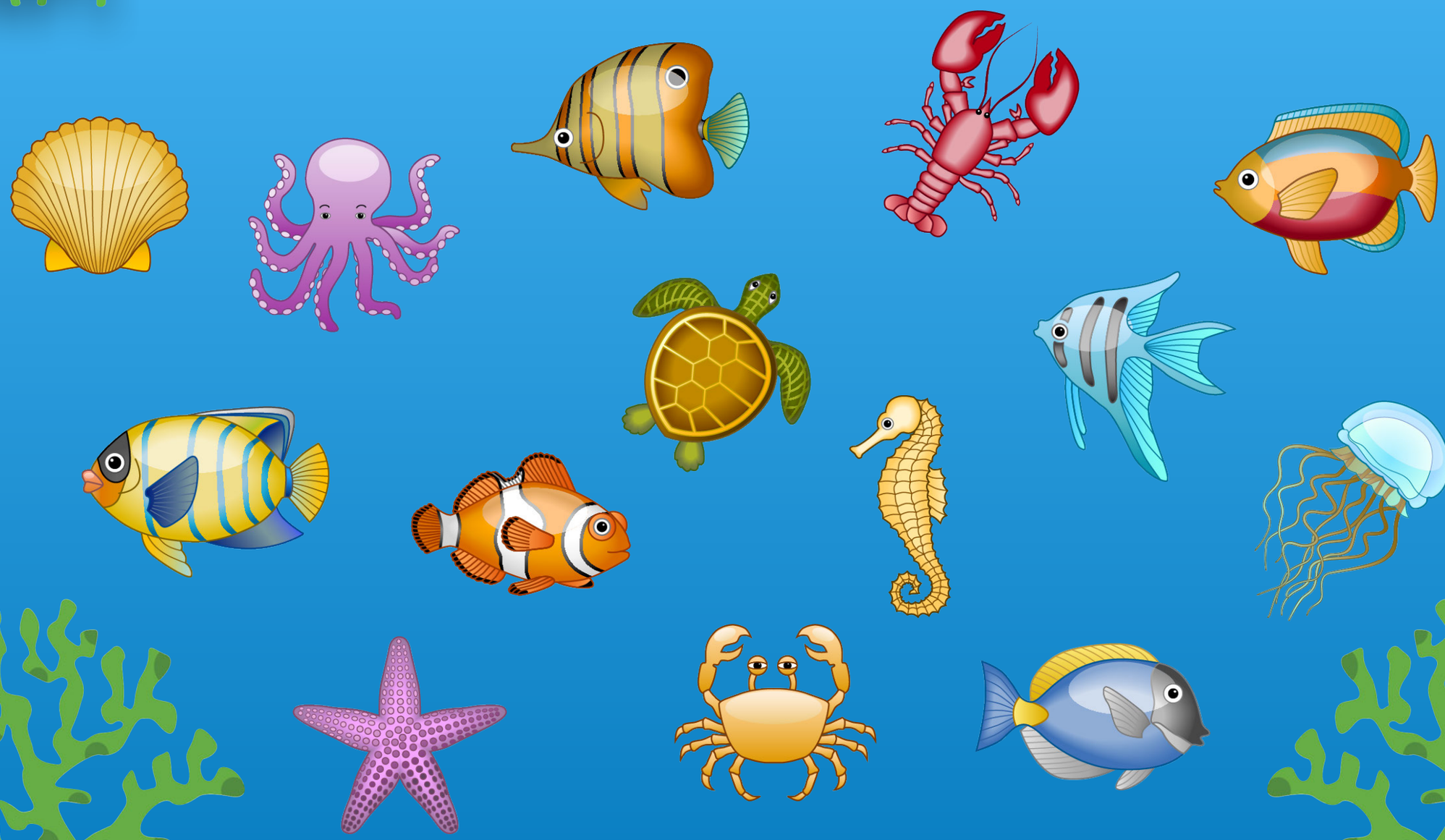

Look carefully at all of these sea creatures - on the next slide, there will be two missing!

Don't rely on the location of each sea creature on the page - their position may change!

Back

Next

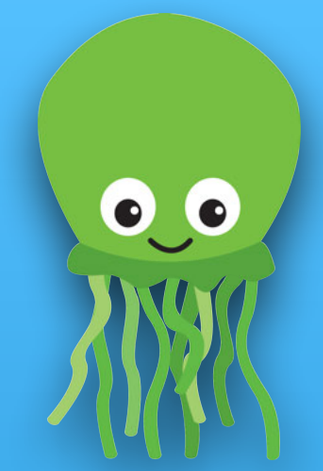

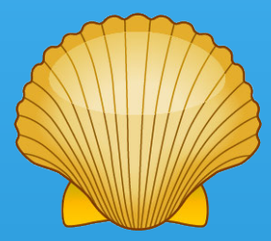

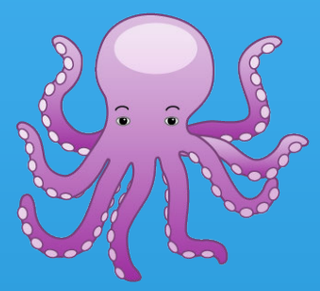

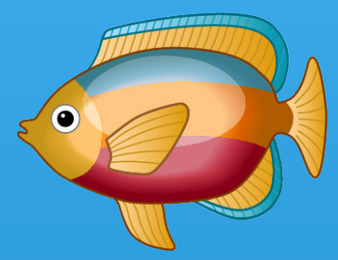

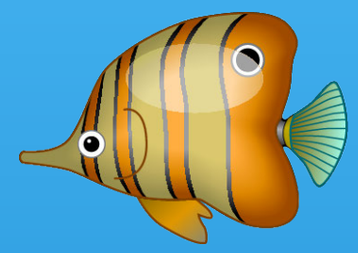

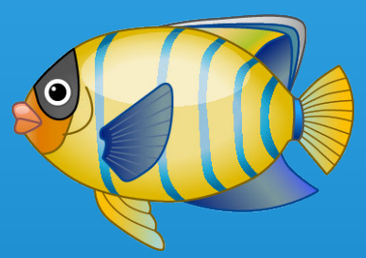

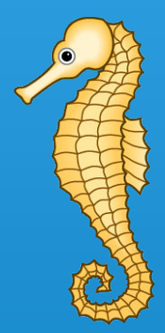

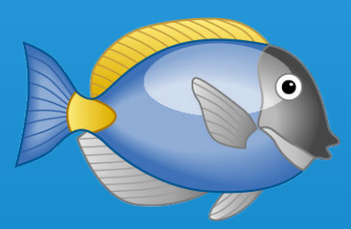

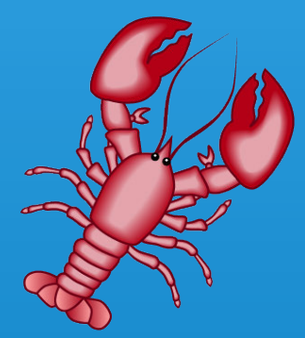

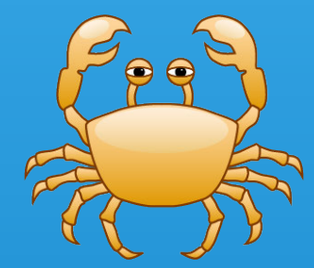

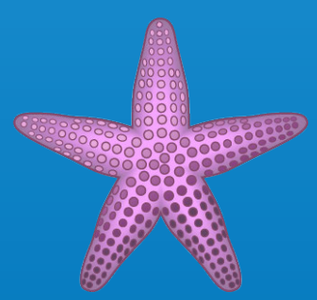

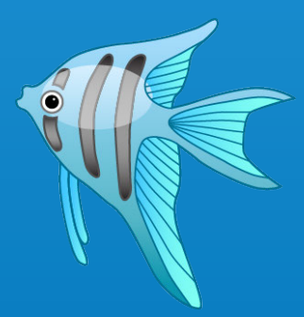

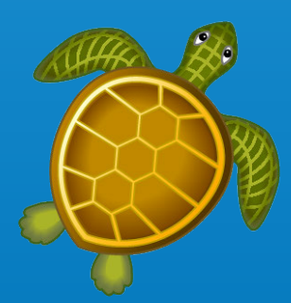

Which two sea creatures are missing?

Back

Next

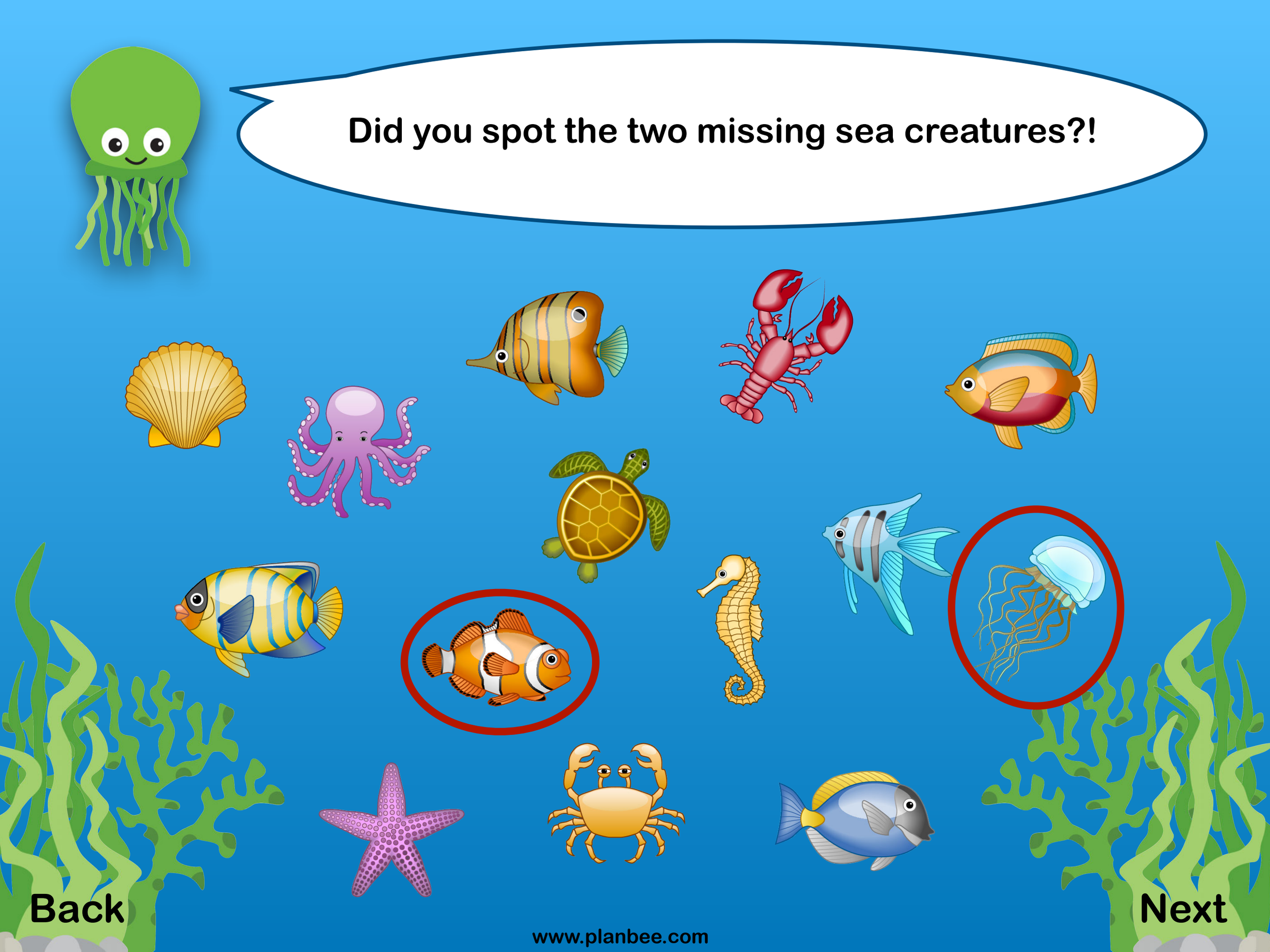
Did you spot the two missing sea creatures?!
Back
Next
www.planbee.com

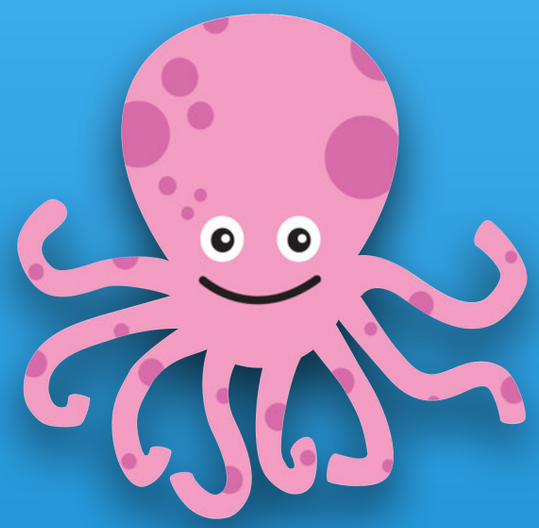

Can you unscramble each set of letters to spell the name of a sea creature?

R O Y S E T

P R M S I H

S H E L L J I F Y

Y A I R G T N S

S E T B O O T L E N P I N H O L D

R E L I L K H E W A L

Back

Next

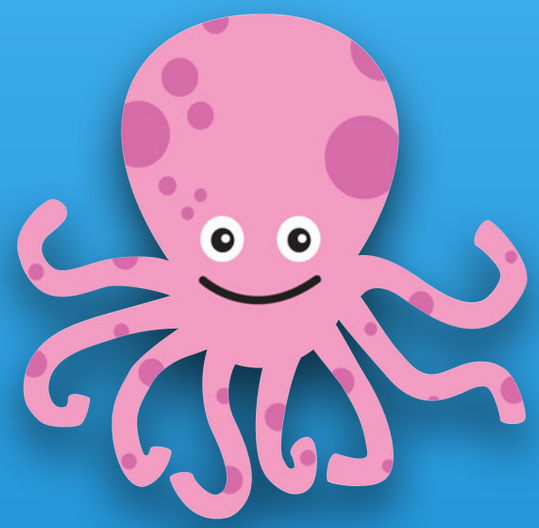

How many of these names did you successfully unscramble?

OYSTER

SHRIMP

JELLYFISH

STINGRAY

BOTTLENOSE DOLPHIN

KILLER WHALE

Back

Next

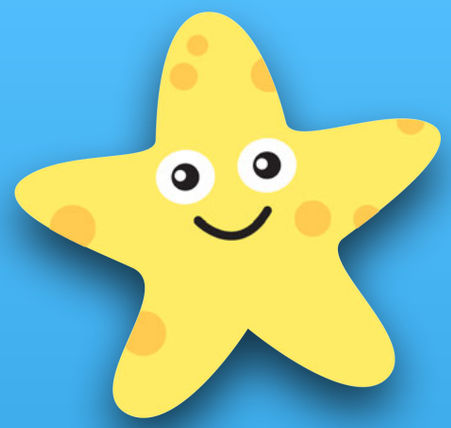

x

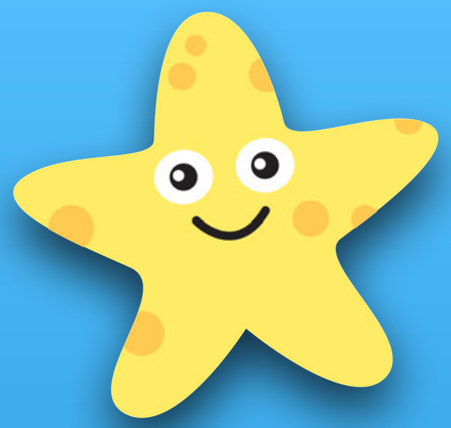

= 36

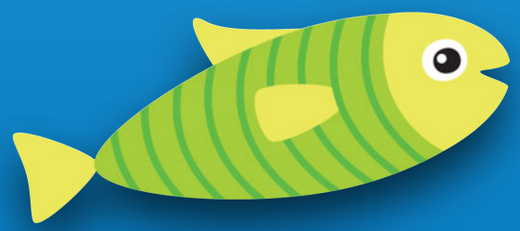

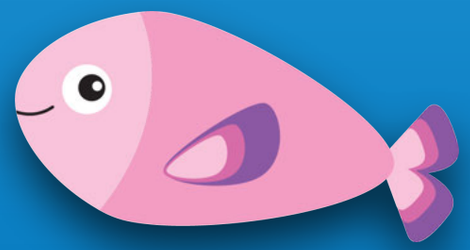

What numbers could each of the starfish be hiding?

How many different answers can you find?

Back

Next

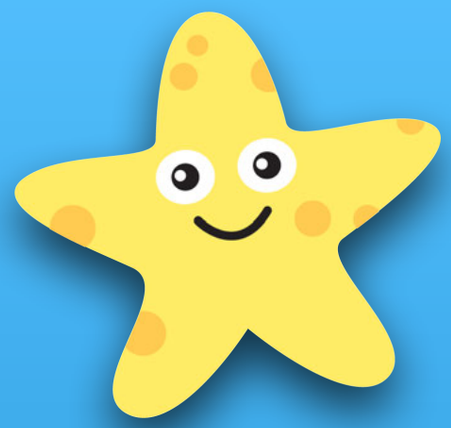 x 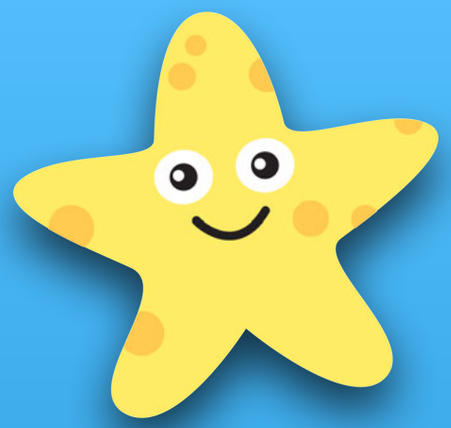 = 36

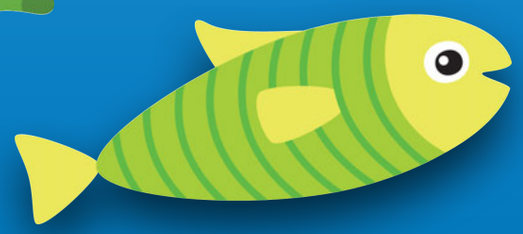

1 x 36 = 36
or
36 x 1 = 36

2 x 18 = 36
or
18 x 2 = 36

3 x 12 = 36
or
12 x 3 = 36

4 x 9 = 36
or
9 x 4 = 36

6 x 6 = 36

Did you find all of these answers?

Back

Next