Count forwards and backwards within 50

1 Complete the number tracks.

a)

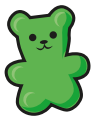	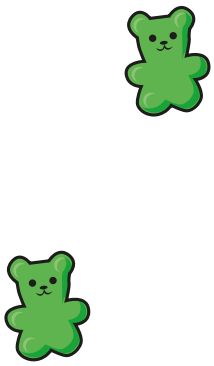	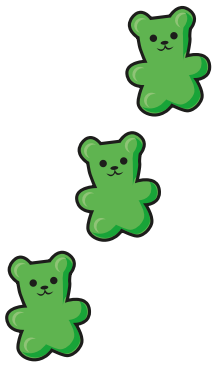	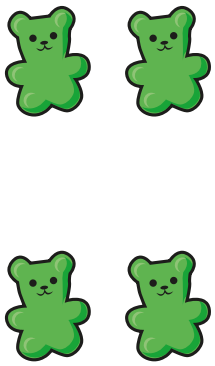	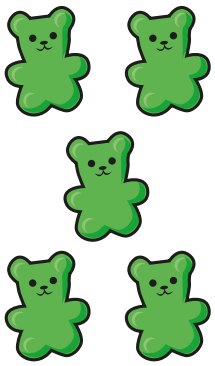
1	2			

b)

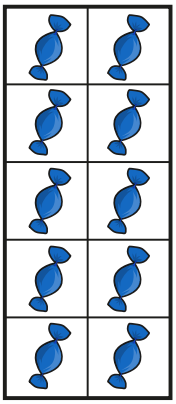	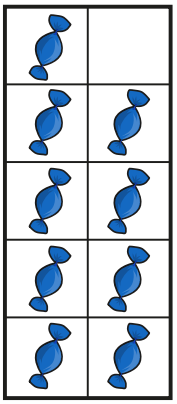	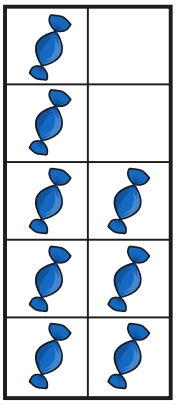	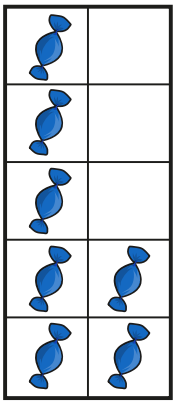	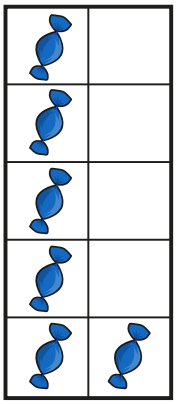
10	9			

c)

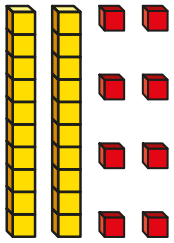	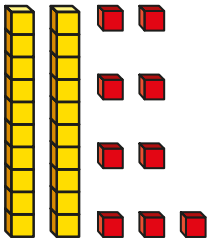	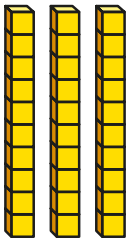	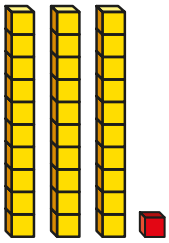	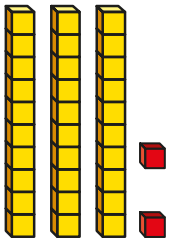
28	29			

d)

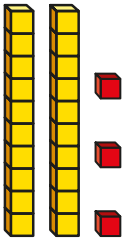	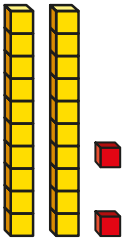	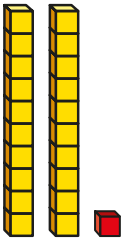	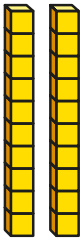	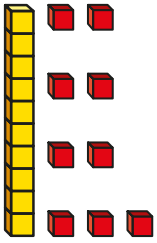
23				

2 Complete the number tracks.

a)

17	18	19							

b)

41	42	43							

c)

9	8	7							

d)

36	35	34							

3 **a)** Which number comes **before** 14? ☐

b) Which number comes **after** 32? ☐

c) What are the next two numbers **after** 29?

☐ and ☐

4 Complete the number track.

				24	23				

© White Rose Maths 2020